Name _____ Date _____

Write the name of each 3-dimensional solid.

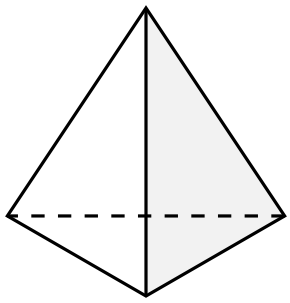

_____

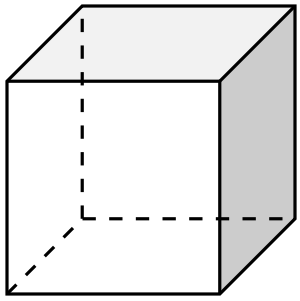

_____

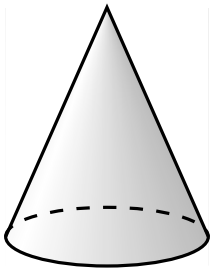

_____

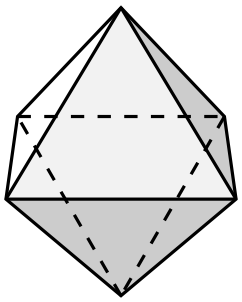

_____

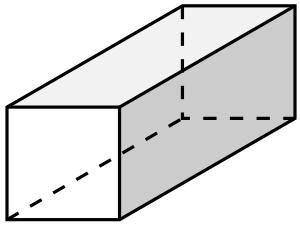

_____

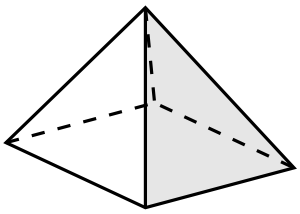

_____

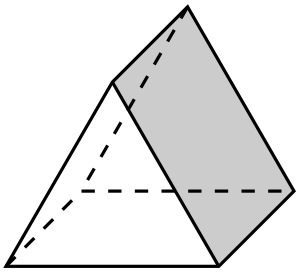

_____

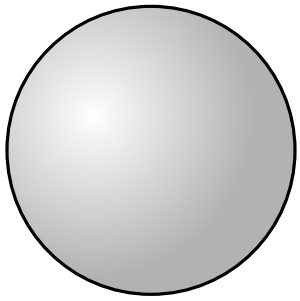

_____

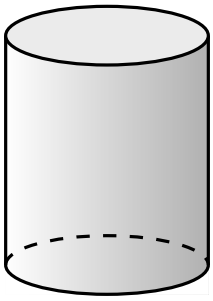

_____

# Answer Key

Write the name of each 3-dimensional solid.

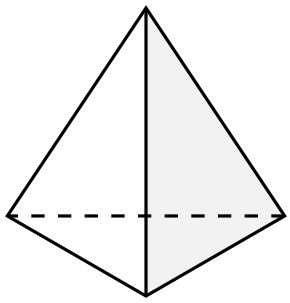

tetrahedron

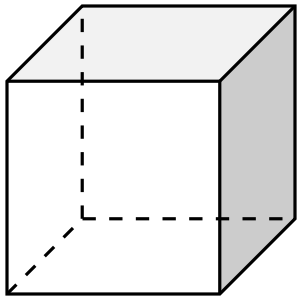

cube

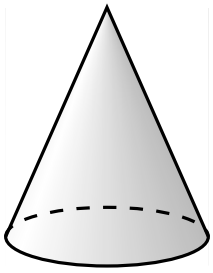

cone

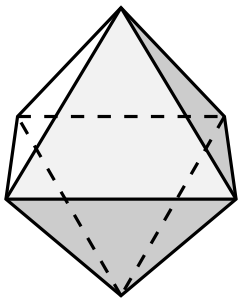

octahedron

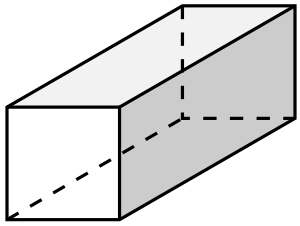

rectangular prism

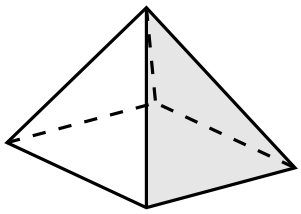

square pyramid

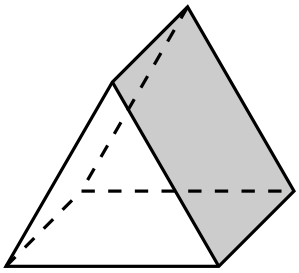

triangular prism

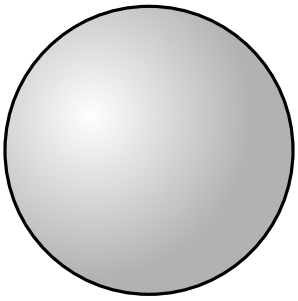

sphere

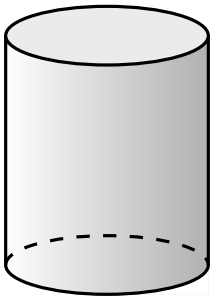

cylinder